Name : _____ Score : _____

Teacher : _____ Date : _____

Answer the Questions Based on the Venn Diagram

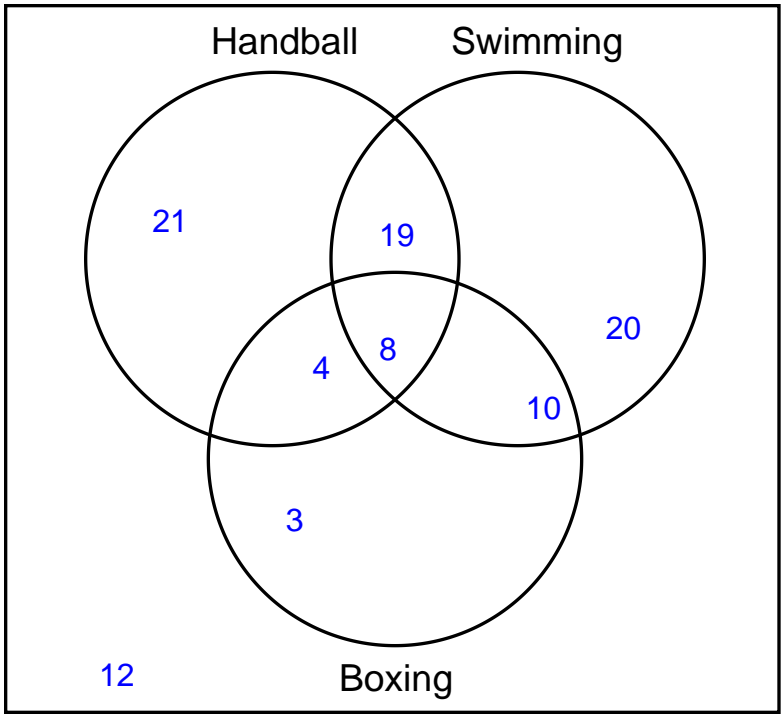

1) How many students like both Handball and Swimming ? ____

2) How many students do not like both Handball and Swimming ? ____

3) How many students do not like either Handball or Boxing ? ____

4) How many students like Swimming or Boxing ? ____

5) How many students do not like either Swimming or Boxing ? ____

6) How many students like both Handball and Boxing but not Swimming ? ____

7) How many students like both Handball and Boxing ? ____

8) How many students like Handball or Boxing ? ____

9) How many students only like Handball ? ____

10) How many students do not like both Handball and Boxing ? ____

Math-Aids.Com
Venn Diagrams

Name : _____ Score : _____

Teacher : _____ Date : _____

Answer the Questions Based on the Venn Diagram

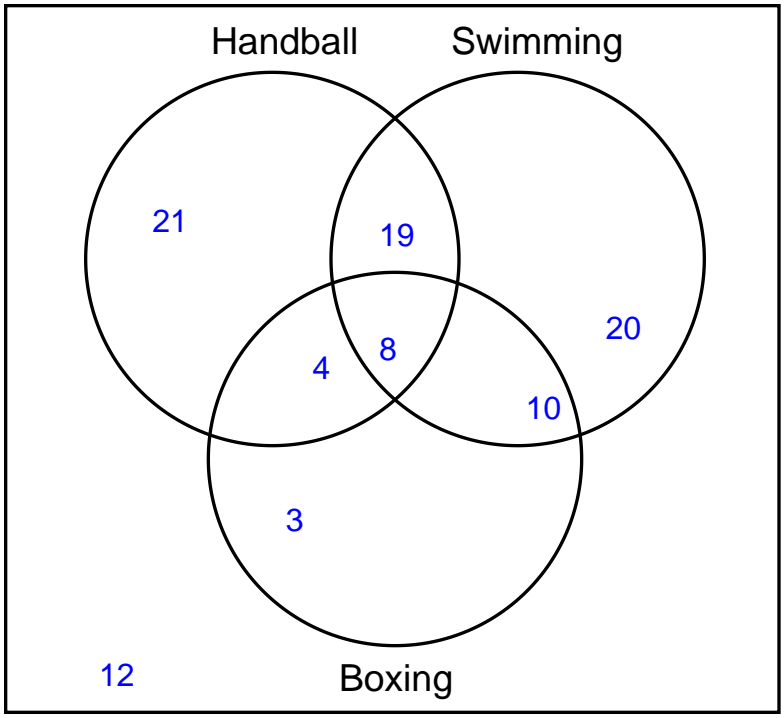

1) How many students like both Handball and Swimming ? 27

2) How many students do not like both Handball and Swimming ? 70

3) How many students do not like either Handball or Boxing ? 32

4) How many students like Swimming or Boxing ? 64

5) How many students do not like either Swimming or Boxing ? 33

6) How many students like both Handball and Boxing but not Swimming ? 4

7) How many students like both Handball and Boxing ? 12

8) How many students like Handball or Boxing ? 65

9) How many students only like Handball ? 21

10) How many students do not like both Handball and Boxing ? 85

Math-Aids.Com
Venn Diagrams