Name : _____ Score : _____

Teacher : _____ Date : _____

Answer the Questions Based on the Venn Diagram

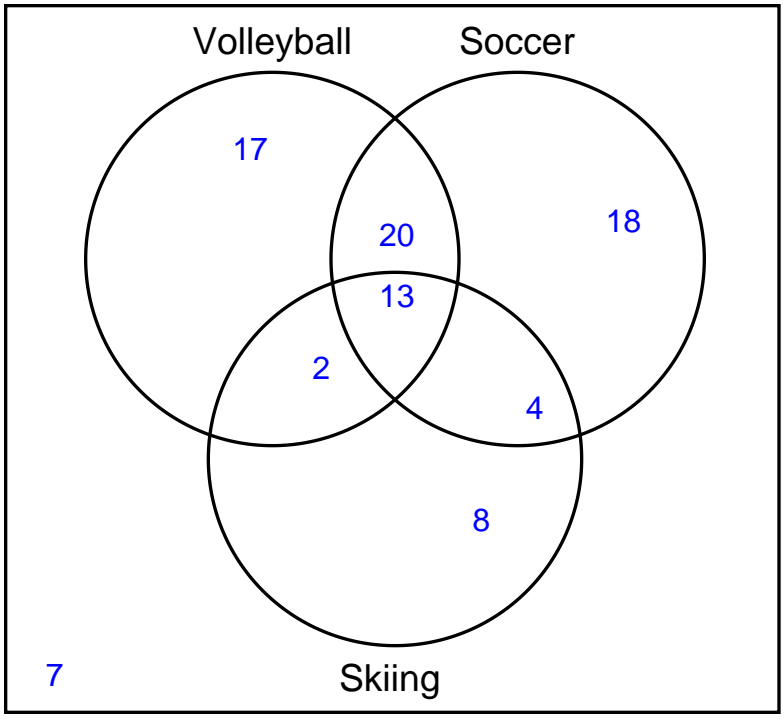

1) How many students like Soccer or Skiing but not Volleyball ? ____

2) How many students do not like both Soccer and Skiing ? ____

3) How many students only like Volleyball ? ____

4) How many students like both Soccer and Skiing but not Volleyball ? ____

5) How many students like both Volleyball and Skiing ? ____

6) How many students do not like either Volleyball or Soccer ? ____

7) How many students like both Soccer and Skiing ? ____

8) How many students like Volleyball or Skiing but not Soccer ? ____

9) How many students do not like both Volleyball and Skiing ? ____

10) How many students like Volleyball or Soccer ? ____

Math-Aids.Com
Venn Diagrams

Name : _____ Score : _____

Teacher : _____ Date : _____

Answer the Questions Based on the Venn Diagram

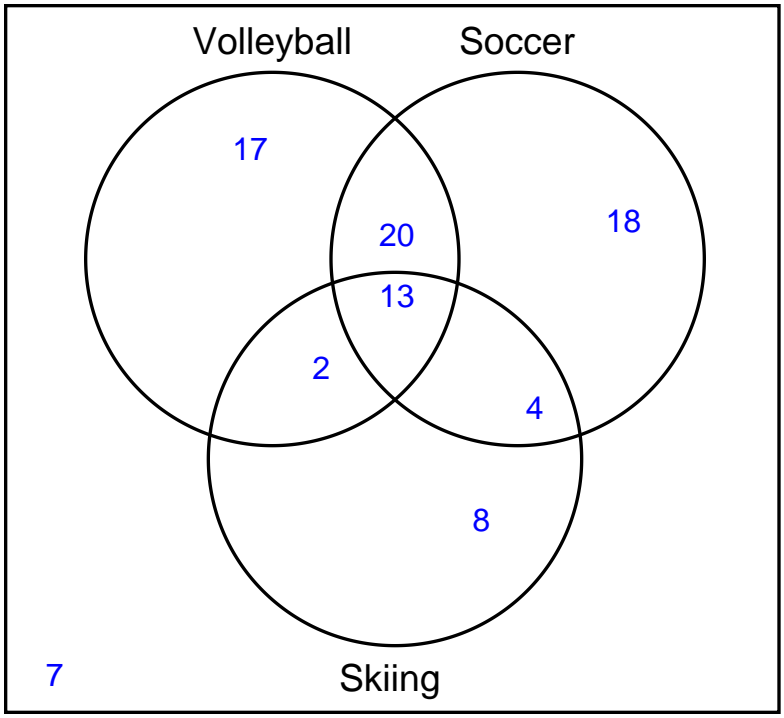

1) How many students like Soccer or Skiing but not Volleyball ? 30

2) How many students do not like both Soccer and Skiing ? 72

3) How many students only like Volleyball ? 17

4) How many students like both Soccer and Skiing but not Volleyball ? 4

5) How many students like both Volleyball and Skiing ? 15

6) How many students do not like either Volleyball or Soccer ? 15

7) How many students like both Soccer and Skiing ? 17

8) How many students like Volleyball or Skiing but not Soccer ? 27

9) How many students do not like both Volleyball and Skiing ? 74

10) How many students like Volleyball or Soccer ? 74

Math-Aids.Com
Venn Diagrams